Bouncing Shoes

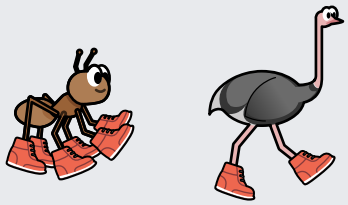

6 + 2 = ☐

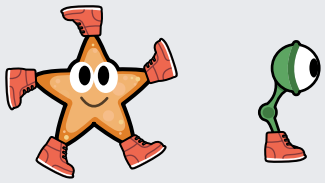

☐ + ☐ = ☐

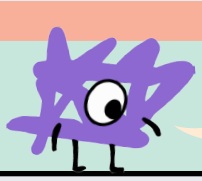

Which friends can make 10?

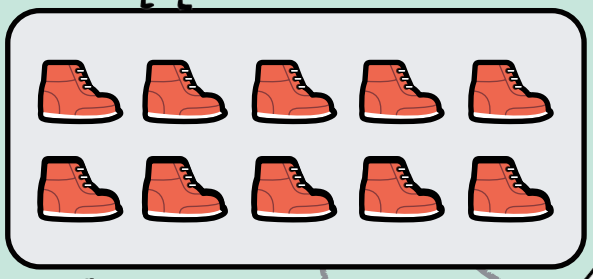

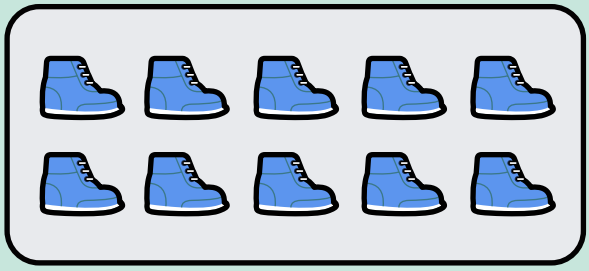

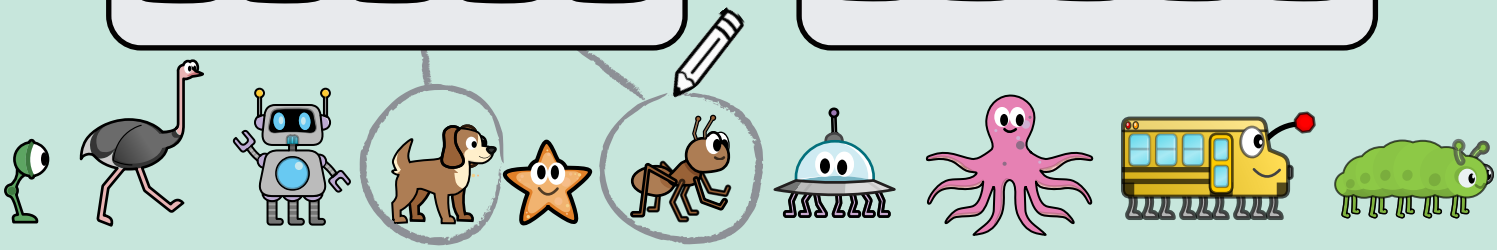

These are two ways to show ☐

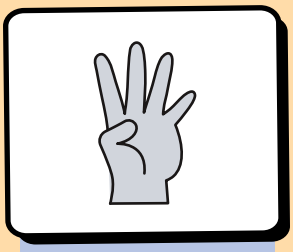

4 + 0

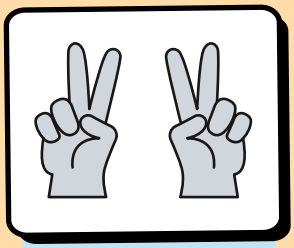

2 + 2

These are two ways to show

6

☐ + ☐

☐ + ☐