SCALE FRACTION

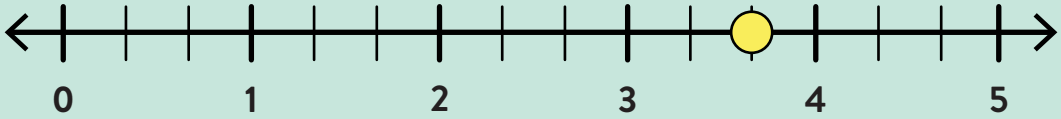

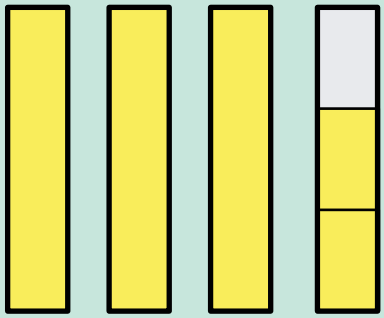

How are these models the same?

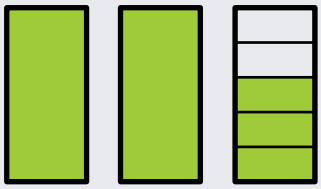

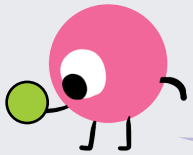

How are these models different?

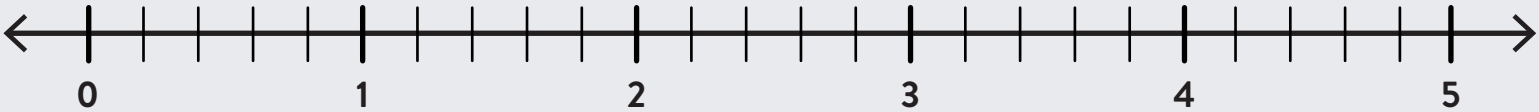

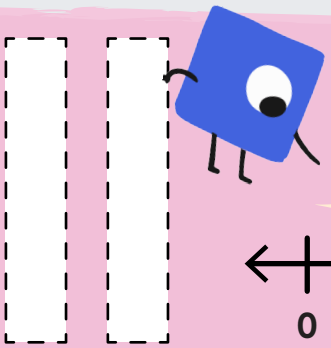

Where does this go on the numberline?

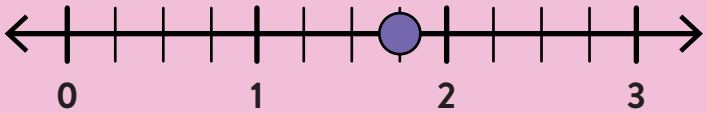

What model goes with this numberline?

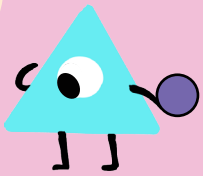

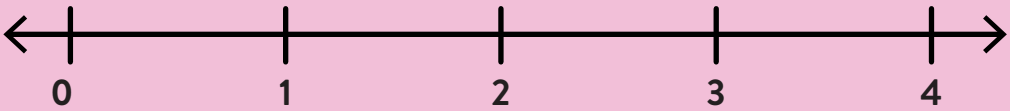

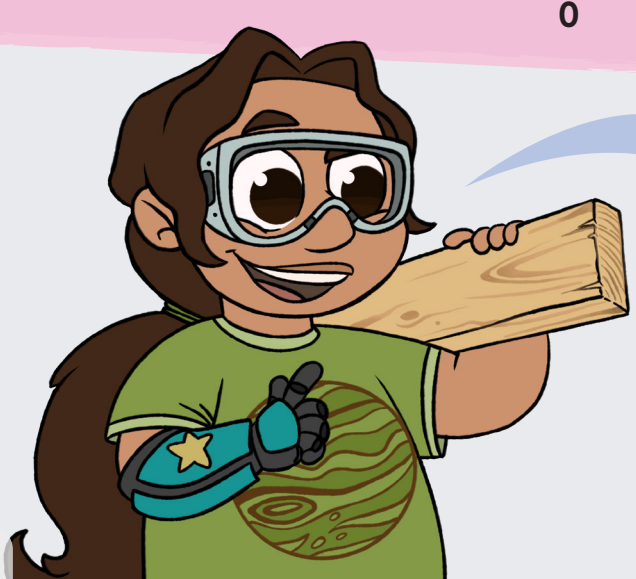

Where would $3\frac{1}{2}$ go on this numberline?

My uncle asked me to cut $\frac{5}{8}$ of this wood board.

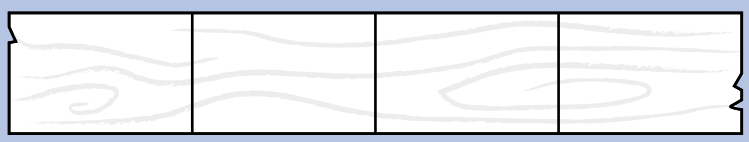

Where should I cut?

How do you know?