Bouncing Shoes

What other numbers fill the rest of the shoes?

1 2 3 4 5 6

How else can I make 10?

☐ + 9 = 10

☐ + ☐ = 10

☐ + ☐ = 10

9	9	10
☐	☐	☐
☐	☐	☐
	2	4