ST Math
Summer Immersion
Grade 5 | Quizzes Answer Key

Module 1 Pre-Quiz

1.

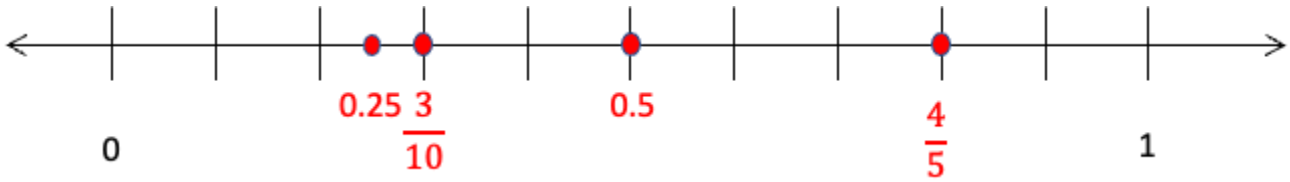

Plot and label the following points on the number line.

   A. 0.5

   B. $\frac{3}{10}$

   C. 0.25

   D. $\frac{4}{5}$

2. Write the following fractions as decimals.

   $\frac{1}{2}$ _0.5_ $\frac{1}{3}$ _0.33_

   $\frac{1}{4}$ _0.25_ $\frac{1}{10}$ _0.1_

3.

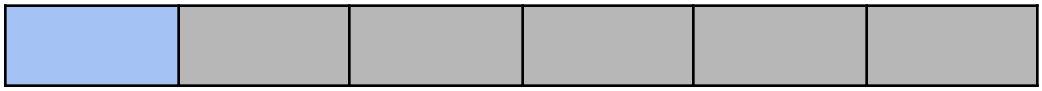

This shape represents $\frac{1}{4}$. Draw $1\frac{1}{2}$.

© 2024 MIND Education. All rights reserved.

ST Math
Summer Immersion
Grade 5 | Quizzes Answer Key

Module 1 Post-Quiz

1.

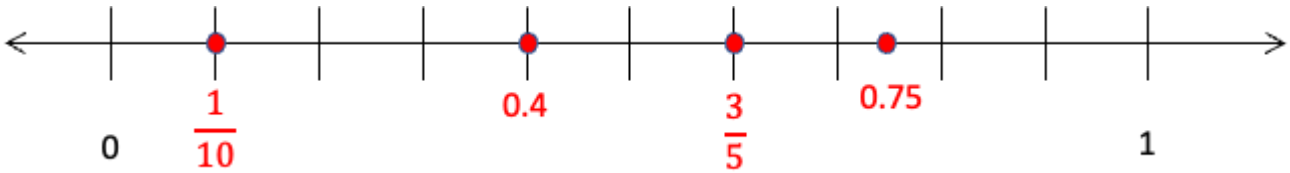

Plot and label the following points on the number line.

   A. 0.75

   B. $\frac{1}{10}$

   C. 0.4

   D. $\frac{3}{5}$

2. Write the following fractions as decimals.

   $\frac{1}{3}$ __0.33__ $\frac{4}{8}$ __0.5__

   $\frac{3}{4}$ __0.75__ $\frac{1}{10}$ __0.1__

3.

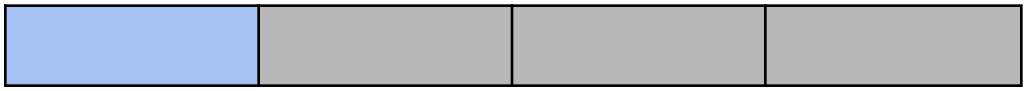

This shape represents $\frac{1}{3}$. Draw $1\frac{2}{6}$.

© 2024 MIND Education. All rights reserved.