ST Math
Summer Immersion
Grade 4 | Quiz

Module 4 Pre-Quiz

Name: _____ Date: _____

1. Logan likes to run on the track. She runs $1\frac{1}{4}$ miles on Monday and Tuesday. She ran $\frac{3}{4}$ miles on Wednesday. How many miles did Logan run in all? Write an equation to show how you got your answer.

2.

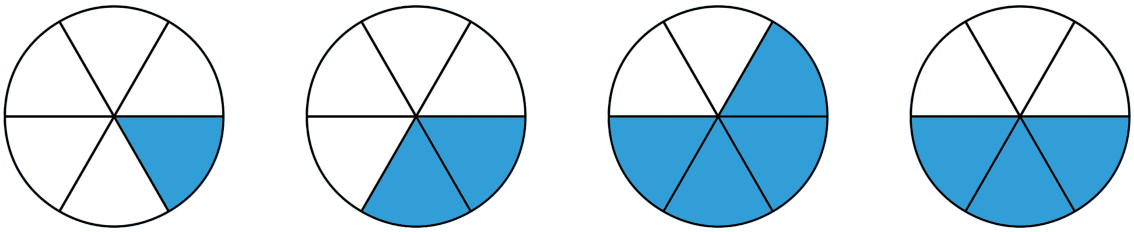

Write an expression to represent the model below and solve.

© 2024 MIND Education. All rights reserved.

ST Math
Summer Immersion
Grade 4 | Quiz

Module 4 Post-Quiz

Name: _____ Date: _____

1. Brian takes his dog on a walk three times a week. Brian and his dog walked $1\frac{2}{3}$ miles on Monday and Tuesday. On Wednesday they walked $\frac{4}{3}$ mile. How many miles did Brian and his dog walk in all? Write an equation to show how you got your answer.

2.

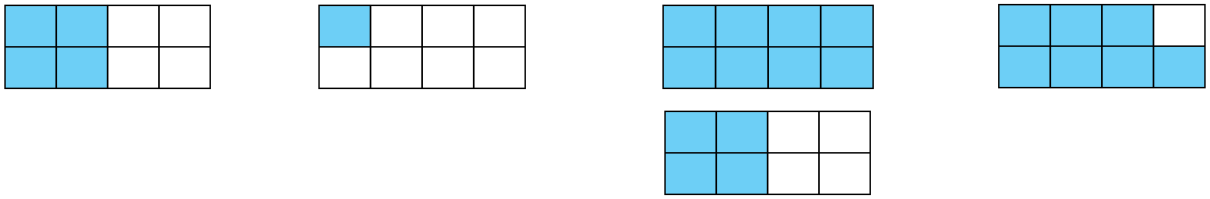

Write an expression to represent the model below and solve.

© 2024 MIND Education. All rights reserved.