ST Math
Summer Immersion
Grade 4 | Quizzes Answer Key

Module 1 Pre-Quiz

1. Circle the fraction that is closer to $\frac{1}{2}$. in each pair of fractions.

$\frac{1}{4}$ or $\frac{2}{4}$ $\qquad$ $\frac{1}{6}$ or $\frac{4}{6}$

$\frac{5}{8}$ or $\frac{2}{8}$ $\qquad$ $\frac{1}{3}$ or $\frac{1}{4}$

2.

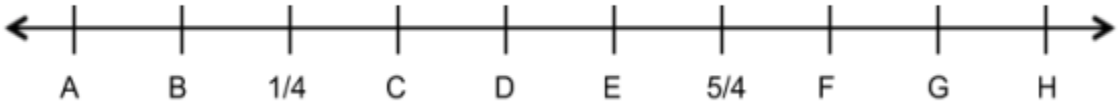

Write the letter next to each number to show where it goes on the number line.

1 ___E___

$\frac{1}{2}$ ___C___

0 ___B___

2 ___H___

$1\frac{1}{2}$ ___F___

$\frac{6}{3}$ ___H___

© 2024 MIND Education. All rights reserved.

ST Math
Summer Immersion
Grade 4 | Quizzes Answer Key

Module 1 Post-Quiz

1. Circle the fraction that is closer to $\frac{1}{2}$. in each pair of fractions.

$\frac{3}{8}$ or $\frac{4}{8}$ $\qquad$ $\frac{2}{6}$ or $\frac{5}{6}$

$\frac{8}{10}$ or $\frac{5}{8}$ $\qquad$ $\frac{1}{3}$ or $\frac{1}{4}$

2.

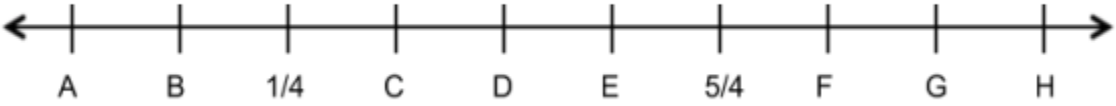

Write the letter next to each number to show where it goes on the number line.

0 B

$\frac{3}{4}$ D

1 E

2 H

$1\frac{1}{4}$ F

$\frac{4}{4}$ E

© 2024 MIND Education. All rights reserved.

ST Math
Summer Immersion
Grade 4 | Quizzes Answer Key

Module 2 Pre-Quiz

1. Osmar, Anthony, and Reyland each had a large pizza. Osmar cut his pizza into eighths and ate $\frac{6}{8}$ of the pizza. Anthony cut his pizza into fourths and ate $\frac{3}{4}$ of the pizza. Reyland cut his pizza into sixths and ate $\frac{2}{6}$ of the pizza.
   a. Which boy ate the least amount of pizza? *Reyland ate the least amount of pizza.*

   b. Did any of the boys eat the same amount of pizza? If so, who? Explain how you know. *Osmar and Anthony ate the same amount of pizza because $\frac{6}{8}$ is equal to $\frac{3}{4}$.*

2.

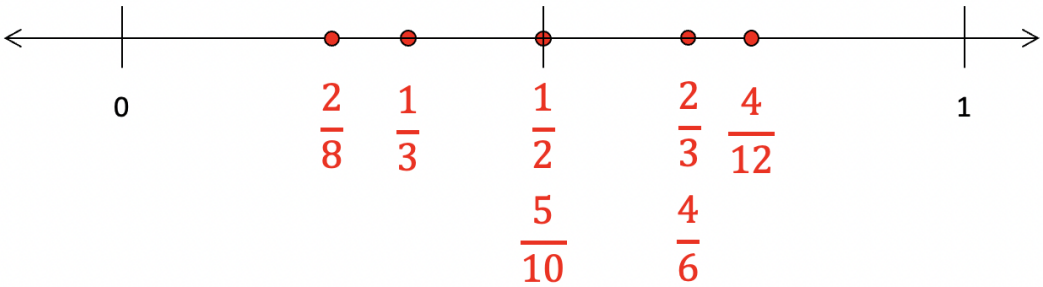

Draw a number line. Use dots to show the location of these fractions and labels.

$\frac{4}{6}$ $\frac{1}{3}$ $\frac{2}{8}$ $\frac{1}{2}$ $\frac{4}{12}$ $\frac{5}{10}$ $\frac{2}{3}$

Drawings will vary. Dots can be estimated, but fractions should be in order.

© 2024 MIND Education. All rights reserved.

ST Math
Summer Immersion
Grade 4 | Quizzes Answer Key

Module 2 Post-Quiz

1. Sidney, Raven, and Jayla were making bracelets. Each girl used purple, white, and pink beads to make their bracelet. Sidney's bracelet had 12 beads and $\frac{3}{12}$ of her bracelet was purple. Raven's bracelet had 8 beads and $\frac{6}{8}$ of her bracelet was purple. Jayla's bracelet had 10 beads and $\frac{2}{10}$ of her bracelet was purple.
   a. Which girl used the least amount of purple beads? *Jayla used the least amount of purple beads.*

   b. Did any of the girls use the same number of purple beads? If so, who? Explain how you know. *None of the girls had the same amount of purple beads. Sidney had 3, Ravan had 6, and Jayla had 2 purple beads.*

2.

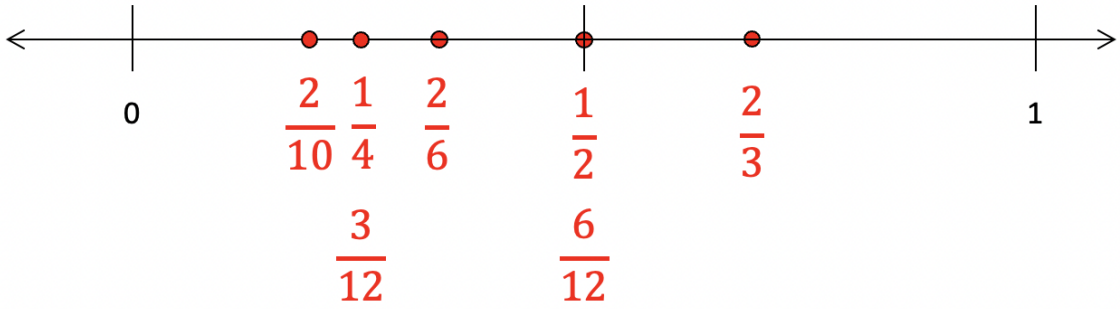

Draw a number line. Use dots to show the location of these fractions and labels.

$\frac{6}{12}$ $\frac{2}{10}$ $\frac{1}{4}$ $\frac{2}{6}$ $\frac{1}{2}$ $\frac{3}{12}$ $\frac{2}{3}$

Drawings will vary. Dots can be estimated but fractions should be in order.

© 2024 MIND Education. All rights reserved.

ST Math
Summer Immersion
Grade 4 | Quizzes Answer Key

Module 3 Pre-Quiz

1.

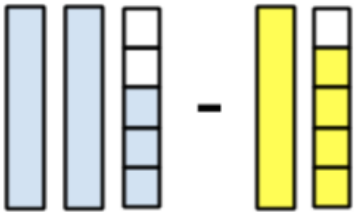

Marti said that the answer to this subtraction problem is $1\frac{1}{5}$. What error do you think Marti made? What would you say to Marti to help her understand the solution to this problem? Use a number line and write an equation to show the solution.

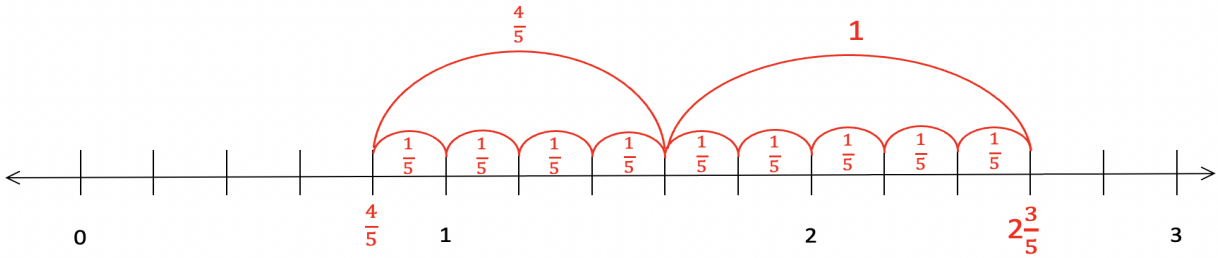

Answers will vary. It looks like Marti took the larger number of blocks and subtracted the smaller number of blocks. 2 blue longs - 1 yellow long = 1 long and 4 yellow cubes - 3 blue cubes = 1 cube. It might help Marti if she divided each of the longs into 5 cubes each, so 13 cubes (or fifths) - 9 cubes (or fifths) = 4 cubes or 4 fifths (4/5)

The equation is $2\frac{3}{5} - 1\frac{4}{5} = \frac{4}{5}$ *OR* $\frac{13}{5} - \frac{9}{5} = \frac{4}{5}$

2.

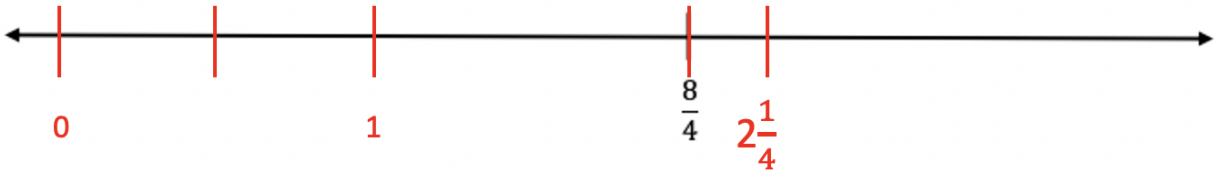

Use the plotted point on this number line to locate $\frac{1}{2} + 1\frac{3}{4}$

Number lines will vary.

© 2024 MIND Education. All rights reserved.

ST Math
Summer Immersion
Grade 4 | Quizzes Answer Key

Module 3 Post-Quiz

1.

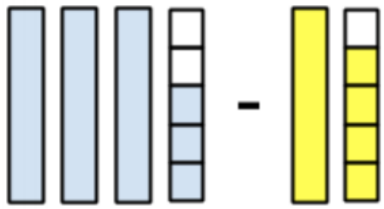

Marti said that the answer to this subtraction problem is $2\frac{1}{5}$. What error do you think Marti made? What would you say to Marti to help her understand the solution to this problem? Use a number line and write an equation to show the solution.

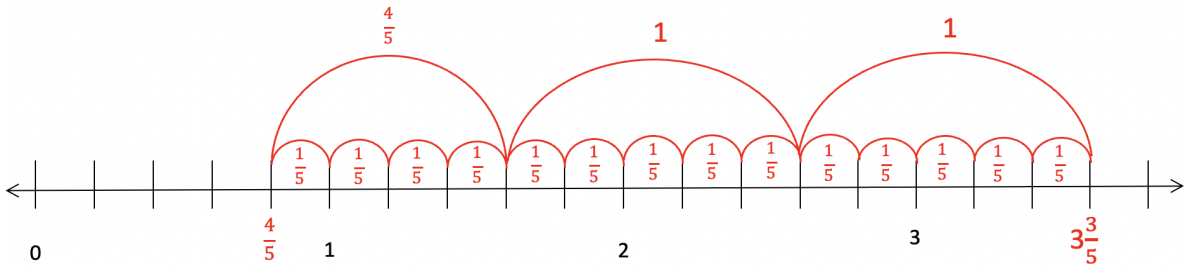

Answers will vary. It looks like Marti took the larger number of blocks and subtracted the smaller number of blocks. 3 blue longs - 1 yellow long = 2 long and 4 yellow cubes - 3 blue cubes = 1 cube. It might help Marti if she divided each of the longs into 5 cubes each, so 18 cubes (or fifths) - 9 cubes (or fifths) = 9 cubes or 9 fifths (1⅘)

The equation is $3\frac{3}{5} - 1\frac{4}{5} = \frac{9}{5}$ *or* $\frac{18}{5} - \frac{9}{5} = \frac{9}{5} = 1\frac{4}{5}$

2.

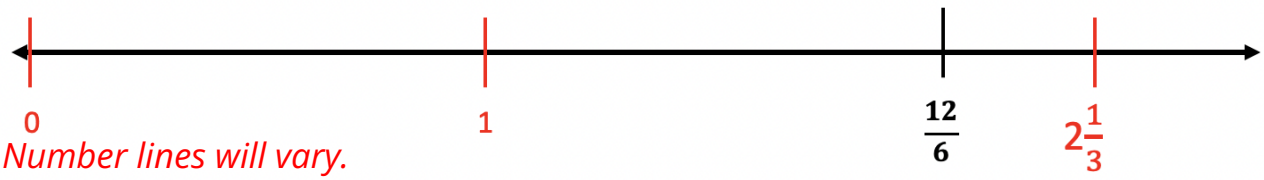

Use the plotted point on this number line to locate $\frac{1}{2} + 1\frac{5}{6}$

Number lines will vary.

© 2024 MIND Education. All rights reserved.

ST Math
Summer Immersion
Grade 4 | Quizzes Answer Key

Module 4 Pre-Quiz

1. Logan likes to run on the track. She runs $1\frac{1}{4}$ miles on Monday and Tuesday. She ran $\frac{3}{4}$ miles on Wednesday. How many miles did Logan run in all? Write an equation to show how you got your answer.

   $1\frac{1}{4} + 1\frac{1}{4} + \frac{3}{4} = 3\frac{1}{4}$

2.

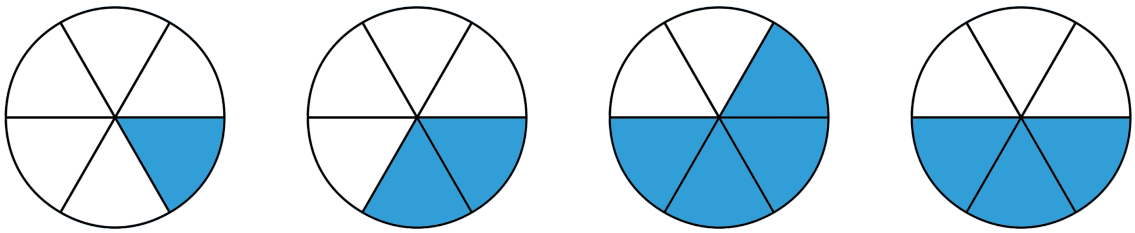

Write an expression to represent the model below and solve.

$\frac{2}{6} + \frac{4}{6} + \frac{1}{6} + \frac{2}{6} = \frac{9}{6}$ *or* $1\frac{3}{6}$ *or* $1\frac{1}{2}$

© 2024 MIND Education. All rights reserved.

ST Math
Summer Immersion
Grade 4 | Quizzes Answer Key

Module 4 Post-Quiz

1. Brian takes his dog on a walk three times a week. Brian and his dog walked $1\frac{2}{3}$ miles on Monday and Tuesday. On Wednesday they walked $\frac{4}{3}$ mile. How many miles did Brian and his dog walk in all? Write an equation to show how you got your answer.

   $1\frac{2}{3} + 1\frac{2}{3} + \frac{4}{3} = 4\frac{2}{3}$

2.

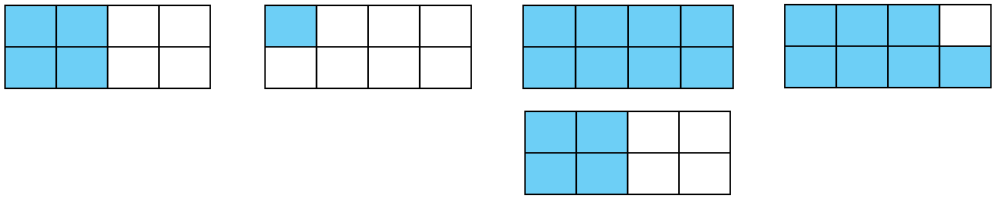

Write an expression to represent the model below and solve.

$\frac{4}{8} + \frac{1}{8} + \frac{12}{8} + \frac{7}{8} = \frac{24}{8}$ *or 3*

© 2024 MIND Education. All rights reserved.

ST Math
Summer Immersion
Grade 4 | Quizzes Answer Key

Module 5 Pre-Quiz

1. Naomi and Reily were racing around the block. Naomi ran around the block with a time of 9.67 minutes. Reily's time was 9.4 minutes. Who was faster? How do you know? *Reily ran faster than Naomi because 9.4 minutes is less time than 9.67 minutes.*

2. Compare. Write >, <, or = in the box.

$\frac{3}{10}$ [=] 0.3

0.72 [<] 0.75

$\frac{4}{100}$ [<] 0.4

$\frac{63}{100}$ [>] $\frac{6}{10}$

3.

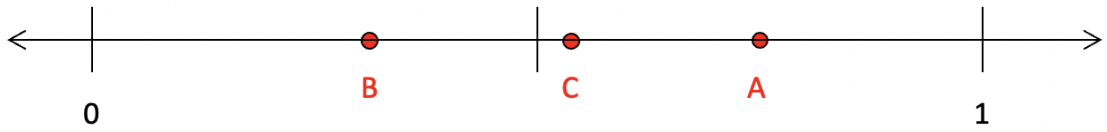

Place a point on the number line for each of the following decimals and label the point. A) 0.75, B) 0.33, and C) 0.55

© 2024 MIND Education. All rights reserved.

Module 5 Post-Quiz

1. Arman's house is 0.8 miles from school. Mateo's house is 0.75 miles from school. Who lives closer to school? How do you know? *Mateo lives closer to school because 0.75 miles is less than 0.8 miles.*

2. Compare. Write >, <, or = in the box.

$\frac{7}{100}$ [<] 0.7

0.33 [<] 0.39

0.6 [=] $\frac{6}{10}$

$\frac{44}{100}$ [>] $\frac{4}{10}$

3.

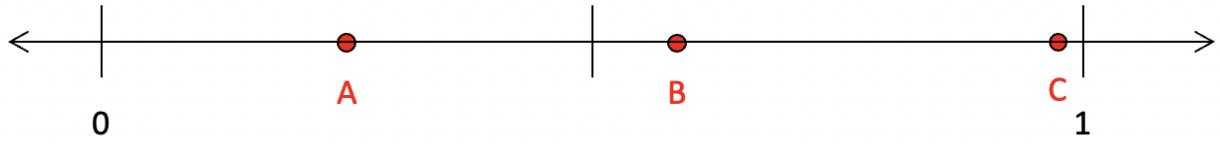

Place a point on the number line for each of the following decimals and label the point. A) 0.25, B) 0.6, and C) 0.98

© 2024 MIND Education. All rights reserved.