ST Math
Summer Immersion
Grade 3 | Quizzes Answer Key

Module 1 Pre-Quiz

1. Circle the fraction that is closer to $\frac{1}{2}$ in each pair of fractions.

$\frac{1}{4}$ or $\frac{2}{4}$

$\frac{1}{6}$ or $\frac{4}{6}$

$\frac{5}{8}$ or $\frac{2}{8}$

$\frac{3}{4}$ or $\frac{2}{4}$

2.

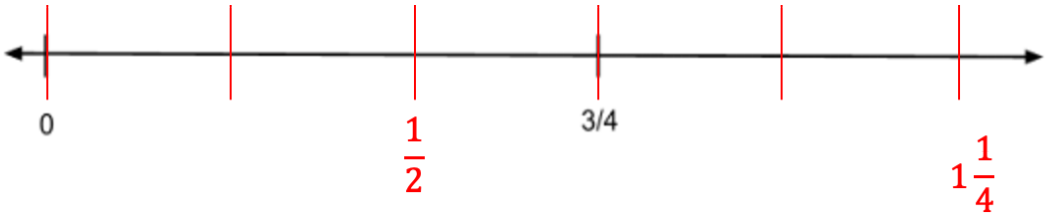

Use the plotted points on this number line to locate $\frac{1}{2}$ and $1\frac{1}{4}$.

© 2024 MIND Education. All rights reserved.

ST Math
Summer Immersion
Grade 3 | Quizzes Answer Key

Module 1 Post-Quiz

1. Circle the fraction that is closer to $\frac{1}{2}$ in each pair of fractions.

$\frac{3}{6}$ or $\frac{1}{4}$

$\frac{5}{6}$ or $\frac{2}{6}$

$\frac{1}{4}$ or $\frac{2}{4}$

$\frac{6}{8}$ or $\frac{3}{8}$

2.

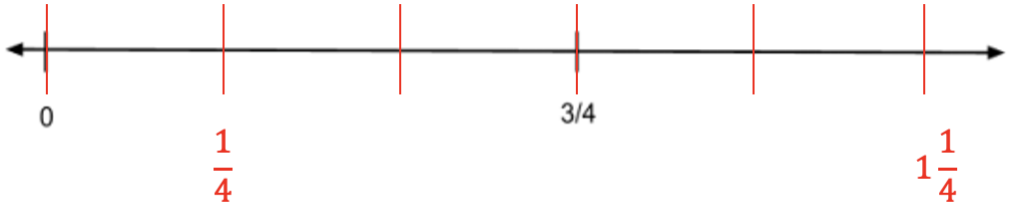

Use the plotted points on this number line to locate $\frac{1}{4}$ and $1\frac{1}{4}$.

© 2024 MIND Education. All rights reserved.